Time for a Hero

Activity Sheet

Name: _____ Class: _____

Circle the clock that shows the correct time.

1

2:30

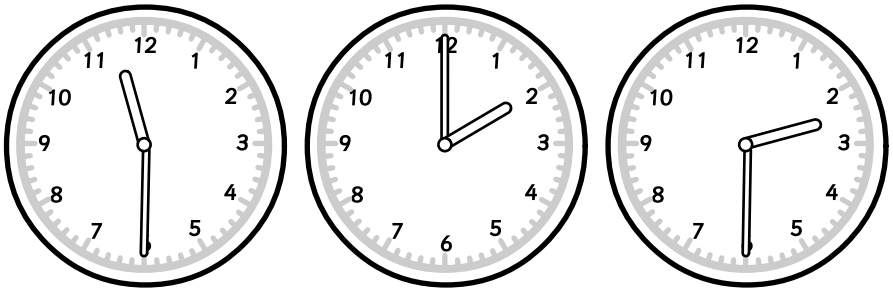

2

5:00

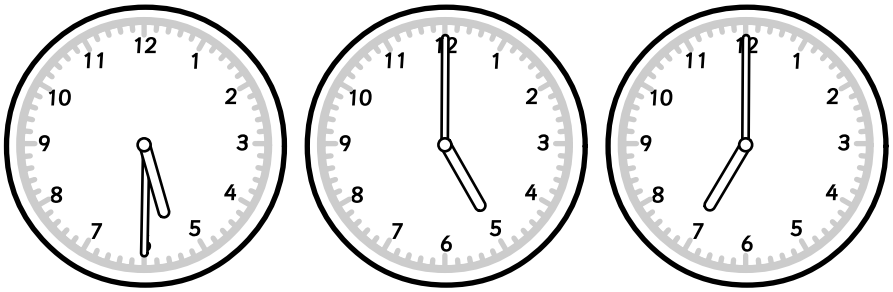

3

12:30

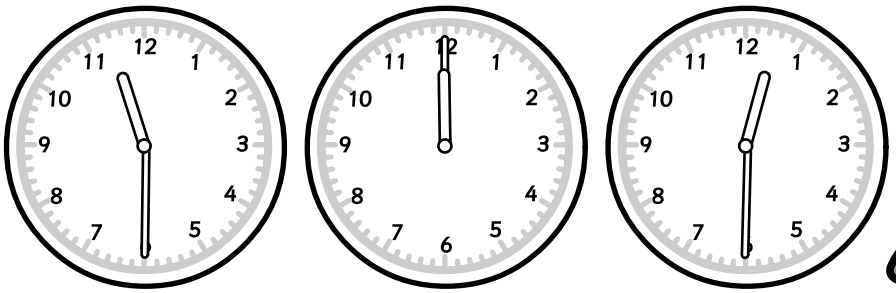

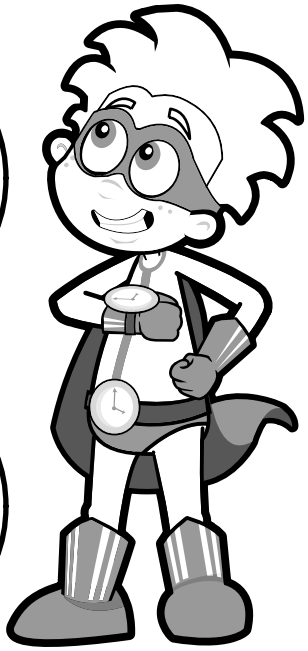

Write the time shown on the clock.

4

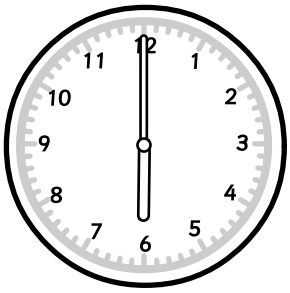

_____

5

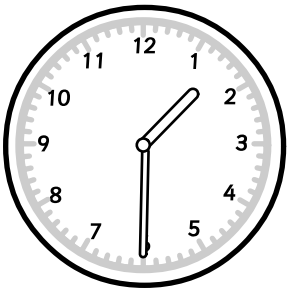

_____

6

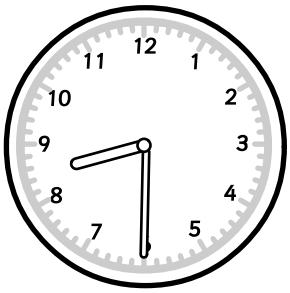

_____

7

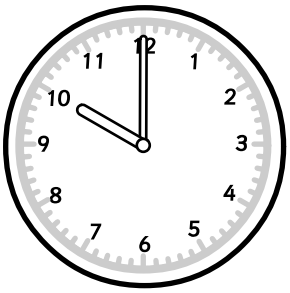

_____

© Edmentum